# Friday, Feb 17

## The "Anatomy" of Confidence Intervals

Many confidence intervals (and all that will be discussed in this class) have the form

$$\overbrace{\text{point estimate} \pm \underbrace{\text{standard score} \times \text{standard error}}_{\text{margin of error}}}^{\text{confidence interval}}.$$

## Confidence Level

The **confidence level** of a confidence interval formula is the probability an interval produced by the formula will contain the parameter *before the data are collected* (after the data are collected the interval either does or does not contain the parameter). It is controlled through the *standard score*.

**Example**: Recall the study with the platies. Out of a sample of 84 observations, the yellow-tailed male was preferred on 67 observations. Let $p$ be the *probability* of a preference for the yellow-tailed male. Let $p$ be the probability that a female will prefer to the yellow-tailed male. What is our estimate of $p$ using the confidence interval

$$\hat{p} \pm z\sqrt{\hat{p}(1-\hat{p})/n},$$

with a *confidence level* of 95%?

How about a confidence level of 90% or 99%? Note that we can look up $z$ for *any* desired confidence level using statdistributions.com.

| Level | $z$ |
|---|---|
| 68% | 0.994 |
| 90% | 1.645 |
| 95% | 1.960 |
| 99% | 2.576 |

Suppose that $p = 0.8$. What would happen if we repeated the study many times over, each time computing a confidence interval

$$\hat{p} \pm z\sqrt{\hat{p}(1-\hat{p})/n}.$$

to estimate $p$? Each panel below shows 100 confidence intervals.

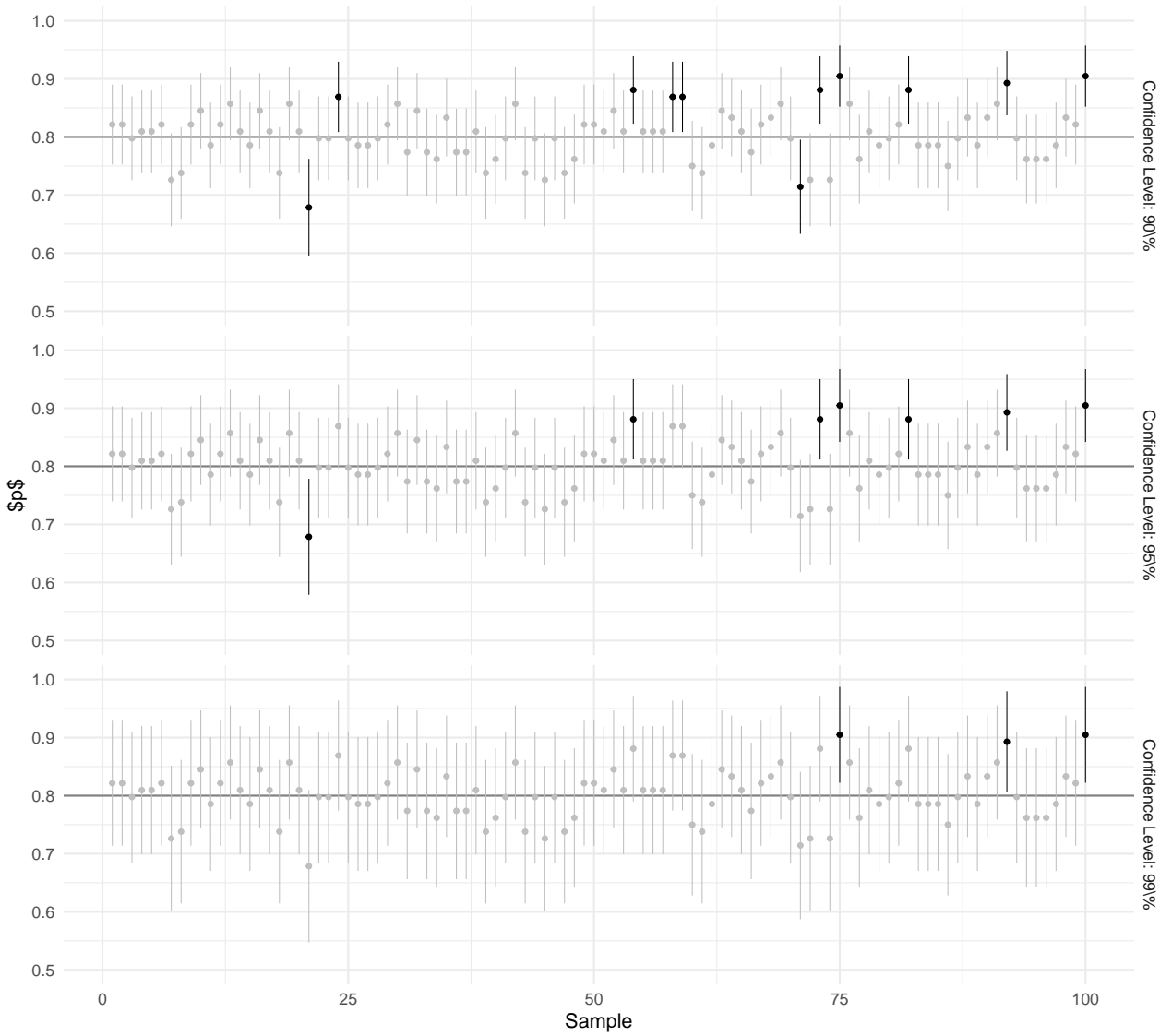

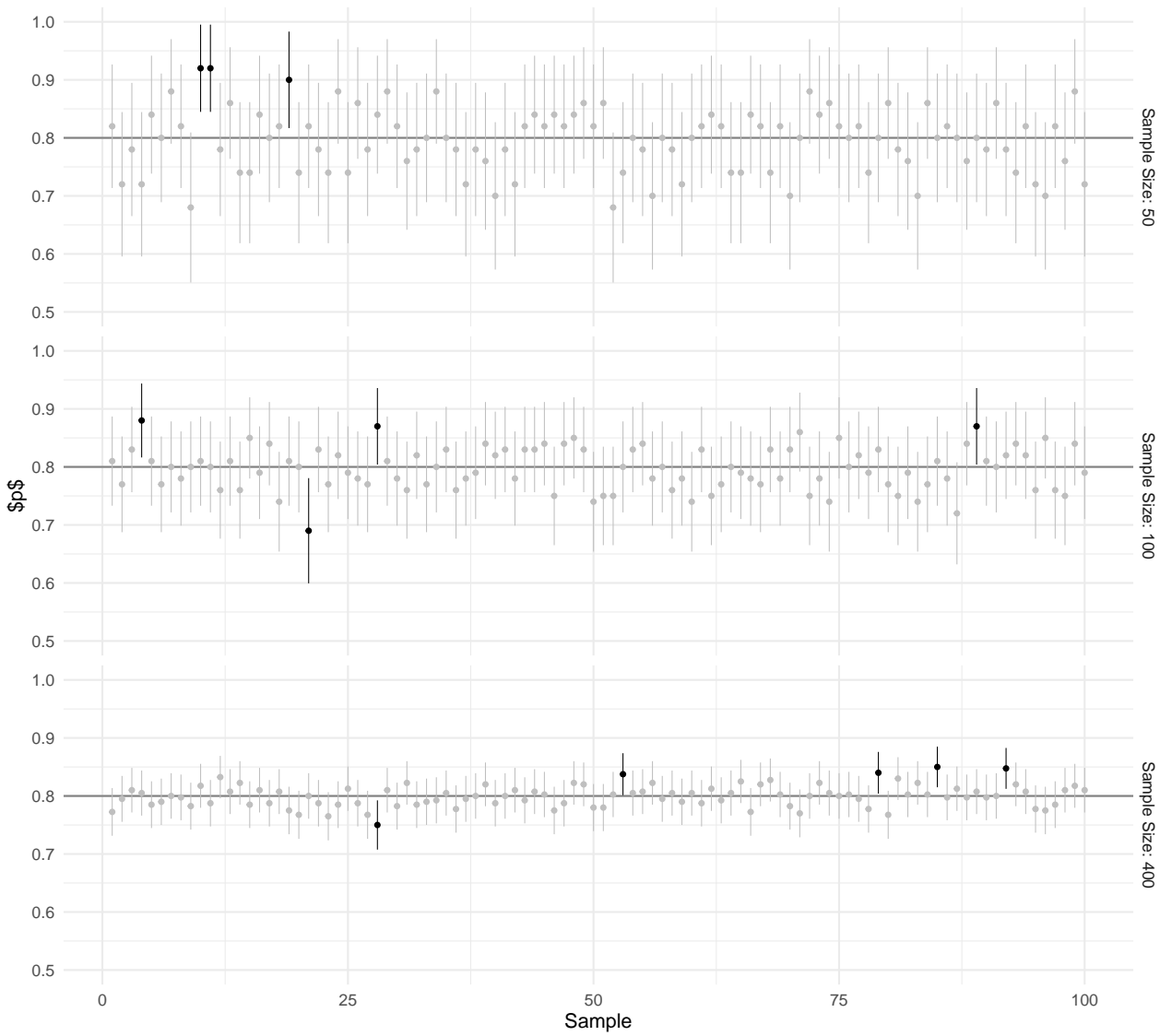
1.0
0.9
0.8
0.7
0.6
0.5
$p$
Sample Size: 50
Sample Size: 100
Sample Size: 400
0
25
50
75
100
Sample

How does increasing the *confidence level* affect the margin of error and confidence interval?

How does increasing the *sample size* affect the margin of error and confidence interval?

Suppose I obtain 1000 samples, and from each sample I computed a confidence interval to estimate $p$ using the formula

$$\hat{p} \pm 1.96\sqrt{\hat{p}(1-\hat{p})/n}.$$

Approximately how many confidence intervals would contain $p$? What if we replaced 1.96 with 2.576?

## Confidence Intervals for $\mu$

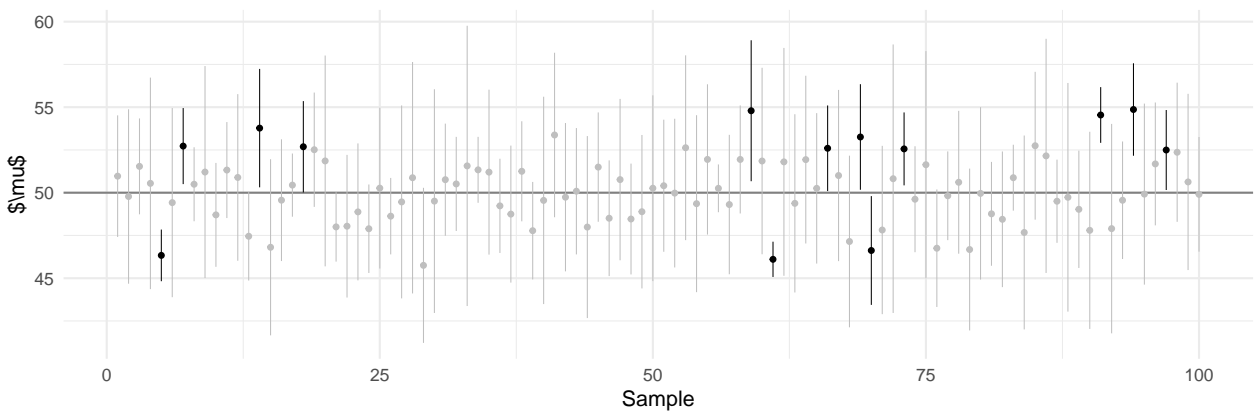

The *actual* confidence level of the confidence interval

$$\bar{x} \pm zs/\sqrt{n}$$

is less than the *specified* confidence level, particularly if $n$ is small.

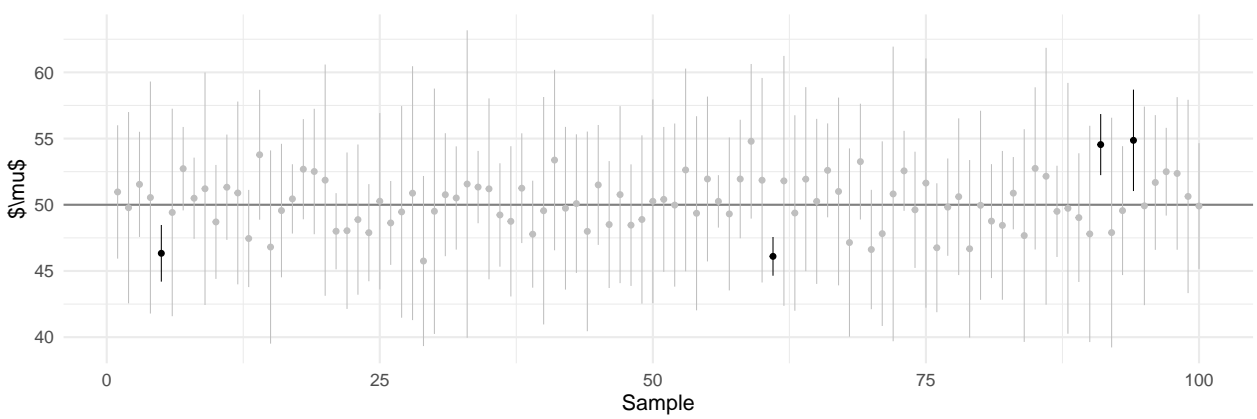

A solution is to modify the confidence interval as

$$\bar{x} \pm ts/\sqrt{n},$$

where $t$ is a "t-score" from the $t$-distribution with degrees of freedom $n-1$.

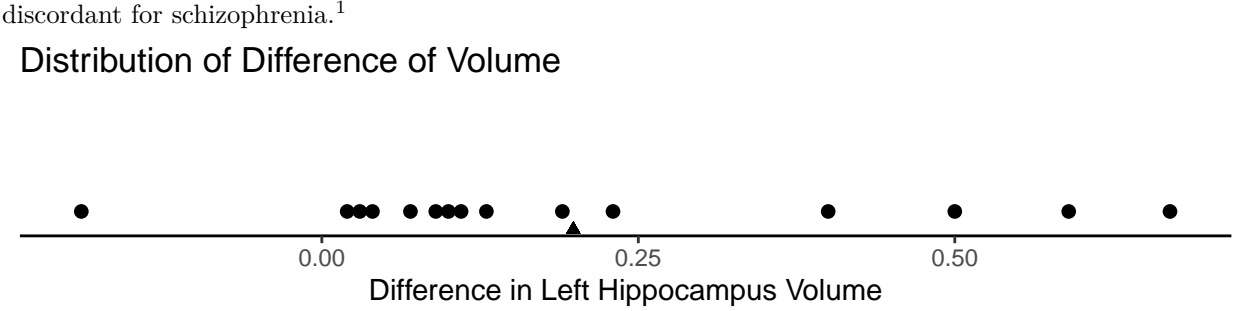

**Example**: Consider the following data from a study of the volume of the left hippocampus for twin pairs discordant for schizophrenia.[1]

[1]Suddath, R. L., Christison, G. W., Torrey, E. F., Casanova, M. F., & Weinberger, D. R. (1990). Anatomical abnormalities in the brains of monozygotic twins discordant for schizophrenia. *New England Journal of Medicine*, *322*, 789–794.

| | Twin | | |
|---|---|---|---|
| Pair | Unaffected | Affected | Difference |
| 1 | 1.94 | 1.27 | 0.67 |
| 2 | 1.44 | 1.63 | -0.19 |
| 3 | 1.56 | 1.47 | 0.09 |
| 4 | 1.58 | 1.39 | 0.19 |
| 5 | 2.06 | 1.93 | 0.13 |
| $\vdots$ | $\vdots$ | $\vdots$ | $\vdots$ |
| 15 | 2.08 | 1.97 | 0.11 |

The mean difference from the sample is $\bar{x} = 0.2$ cubic cm, and the standard deviation from the sample is $s = 0.24$ cubic cm. Let $\mu$ be the mean difference in volume for the probability distribution of one observation of the difference in mean volume. What are the point estimate, margin of error, and confidence interval (with a confidence level of 95%) for estimating $\mu$?

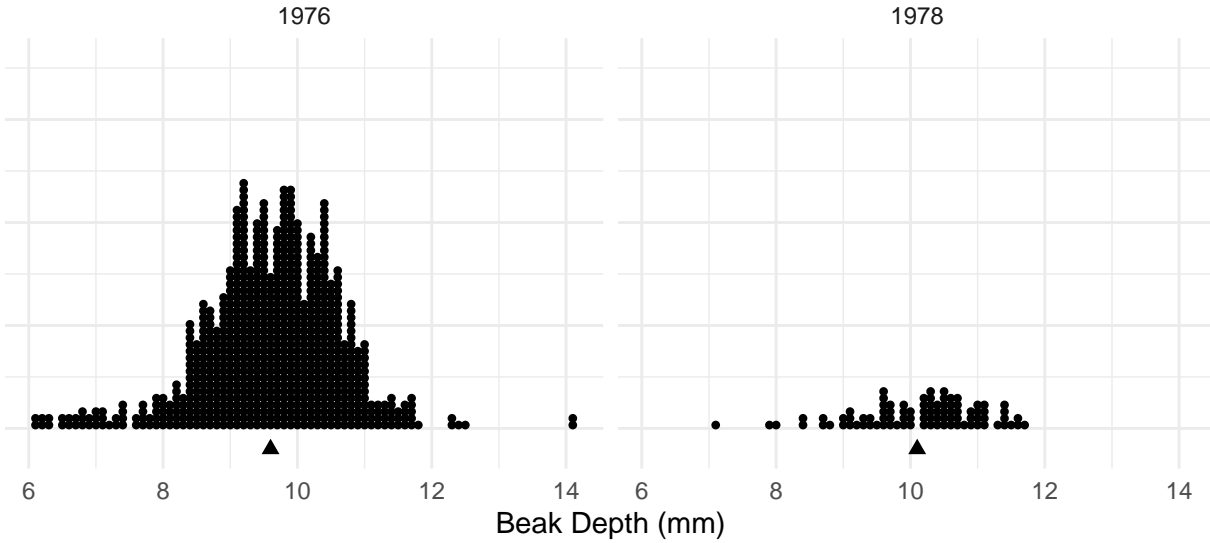

**Example**: Recall the study of beak length of finches on Daphne Major in 1976 and 1978.[2]

Let $\mu_{76}$ and $\mu_{78}$ be the means of the distributions of beak length in 1976 and 1978, respectively (i.e., the mean beak length of *all* finches on the island those years). What are the point estimates, margins of error, and confidence intervals for $\mu_{76}$ and $\mu_{78}$?

| Year | $\bar{x}$ | $s$ | $n$ |
|---|---|---|---|
| 1976 | 9.6 | 1.0 | 751 |
| 1978 | 10.1 | 0.9 | 89 |

**Important**: From now on we will not necessarily being using 2 as our standard score in confidence intervals. For confidence intervals for $p$, look up the value of $z$ corresponding to the desired confidence level. For confidence intervals for $\mu$, look up the value of $t$ corresponding to the desired confidence level *and* degrees of freedom $(n-1)$.

[2]Grant, P. (1986). *Ecology and evolution of Darwin's finches*. Princeton, N.J.: Princeton University Press.